OUR YEAR 5 TUCK SHOP

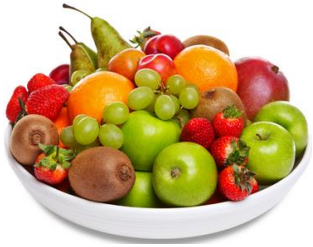	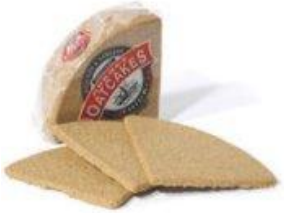	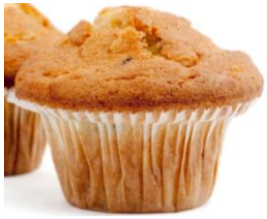	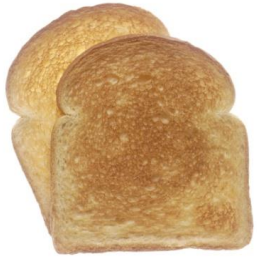	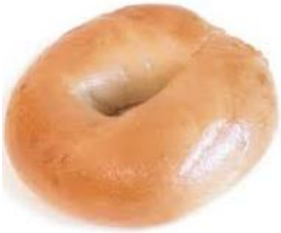
Fresh Fruit 40 p	1 Oatcake and Spread – 20p	Fruit Muffin – 50p	Toast and Spread/Jam – 30p	Bagel and Jam/Spread – 50p
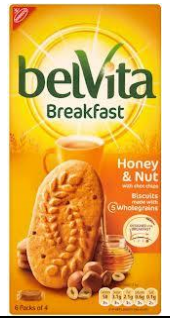	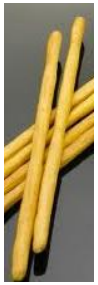	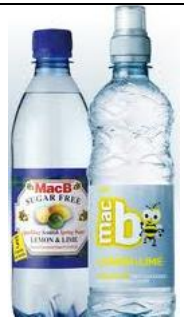	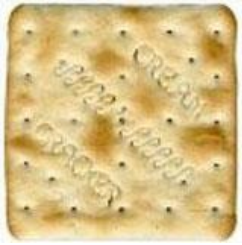	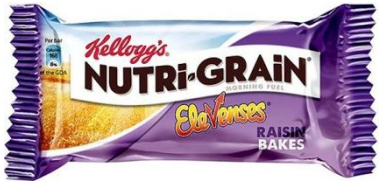
Breakfast Biscuits – 50p a pack	2 Breadsticks – 10p	Flavoured Water – 50p	3 Crackers and Spread – 30p	Cereal Bar – 40p

How much does it cost to buy? Draw the coins you would use to pay with. Then decide whether you can afford to buy it with the money you have.

ITEMS	COST	COINS USED TO PAY	MONEY AVAILABLE	CAN BUY? CAN'T BUY?
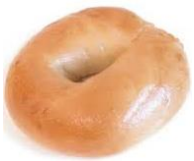 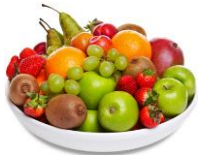			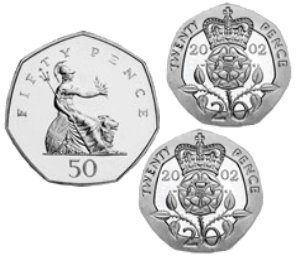	
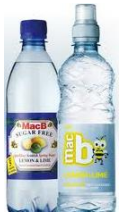 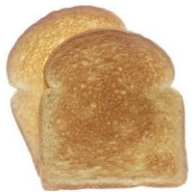			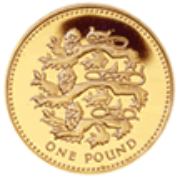	
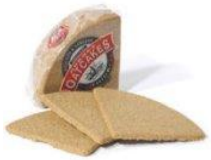 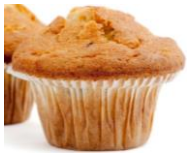			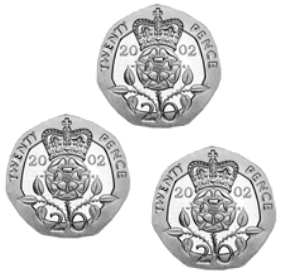	

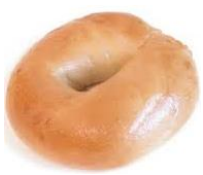 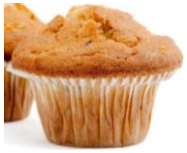			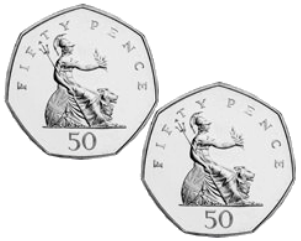 FIFTY PENCE 50 FIFTY PENCE 50	
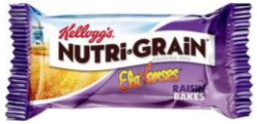 Kellogg's NUTRi-GRAIN RAISIN BAKES 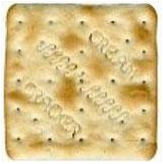			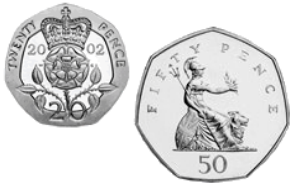 TWENTY PENCE 2002 20 FIFTY PENCE 50	
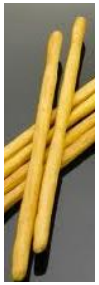 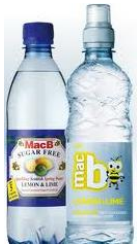 MacB SUGAR FREE mac b 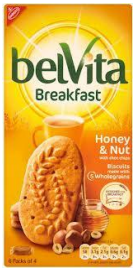 belVita Breakfast Honey & Nut			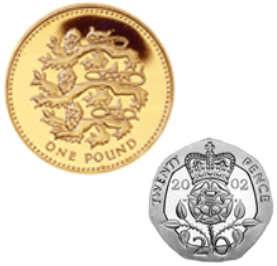 ONE POUND TWENTY PENCE 2002 20	
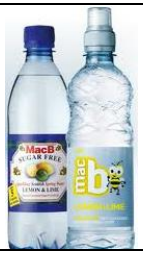 MacB SUGAR FREE mac b 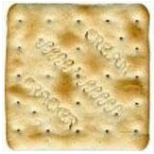			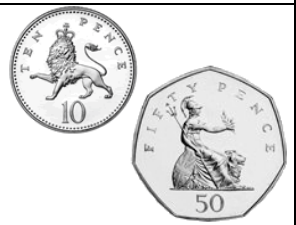 TEN PENCE 10 FIFTY PENCE 50	

Now, work out how much it costs to buy the given quantity of each item

	1	2	3	4	5
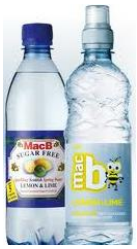					
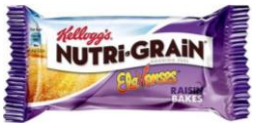					
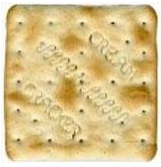					
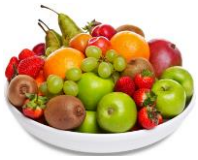					
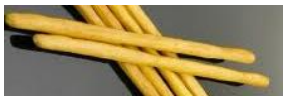					